Worksheet C

Name _____

Cheerios Addition

a. 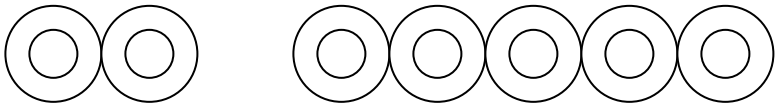

2 + 5 = ☐

b. 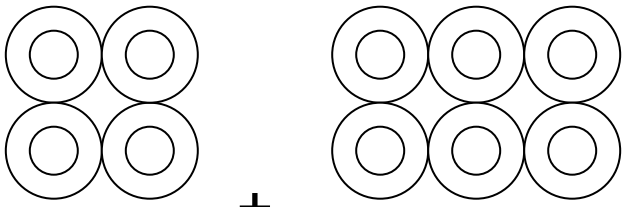

4 + 6 = ☐

c. 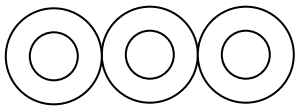

3 + 0 = ☐

d. 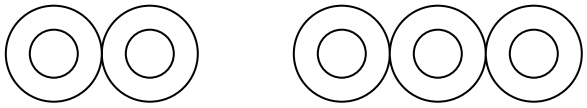

2 + 3 = ☐

e. 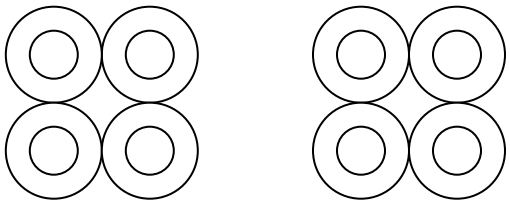

4 + 4 = ☐

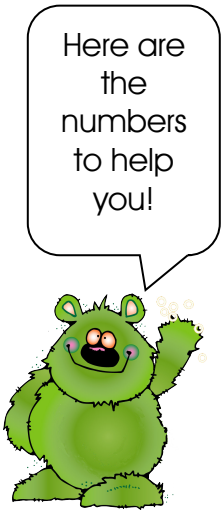

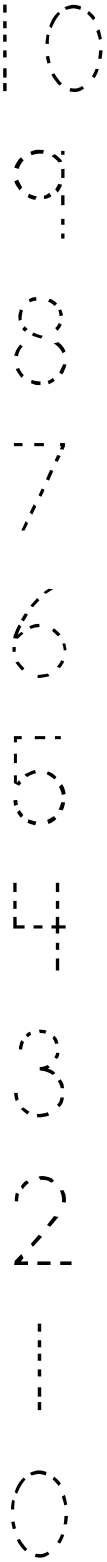

©2011 www.kindergartensos.com

Purpose: When addition is introduced through the use of hands-on manipulatives, it is much easier for young children to visualize the operation. Finding the answer is done via one-to-one correspondence (iteration), and writing down the sum provides the important written/abstract component. Having the numbers along the side provides a visual counting aid for children.